School No. 41363 CBSE Affiliation No. 531390

THE ROYAL SAINIK VIDYAPEETH

12 Km stone Balsamand Road, Hisar, Haryana-125001

(A Premier Institute for NDA)

E-mail: info@trsvp.edu.in M: 99969-10900, 99969-10800 Web: www.trsvp.edu.in

Holiday Homework
Summer Vacations
Class – 4th B

Hindi

याद करने का कार्य - पाठ्य पुस्तक (नवधारा) पाठ 1,2,3 अभ्यास सहित याद करें। हिन्दी व्याकरण पाठ-1,2,3 अभ्यास सहित याद करें।

लिखने का कार्य- पाठ्य पुस्तक-नवधारा-पाठ-1 से 3 (उच्चारण के लिए शब्दों) को उच्चारण सहित लिखे।, अक्षरों की बनावट के साथ दो दिन में एक पेज लिखे सुन्दर लिखाई के साथ ।

रचनात्मक कार्य पाठ्य- पुस्तक-नवधारा-पाठ-2 अनूठा उपहार - पाठ के आधार पर अपने माता-पिता के साथ- डाकघर जाकर उसका पूरा विवरण लिखे।

सामान्य निर्देश:*

- गृहकार्य को साफ और सुव्यवस्थित तरीके से लिखें।

- प्रोजेक्ट और लेखन कार्य को रचनात्मक और आकर्षक बनाएं।

Mathematics

Chapter 1: Numbers

Activity 1: My Number Diary (Math + Observation)

Note down:

The number of steps from your room to the kitchen

Number of books on a shelf

Number of family members' shoes

Write the numbers in numerals and words

Arrange the numbers in ascending and descending order

Learning Outcome: Understanding number sense and sequencing

Activity 2: Big Numbers Around Us (Math + GK)

Find 5 large numbers in real life (like population, mobile numbers, car prices, electricity bill, or cricket scores).

Write them in:

Numerals

Expanded form

Place value chart

Learning Outcome: Apply number system in real-life context

Chapter 2: Addition and Subtraction

Activity 3: Grocery Math (Math + Financial Literacy)

Ask your parents for a simple grocery list (5 items with prices).

Write:

The name and price of each item

Add them to find the total cost

Assume you paid Rs. 500 – subtract to find the balance returned

Learning Outcome: Use of operations in real-life money transactions

Activity 4: Solve It Yourself! (Math Puzzle Time)

Create 3 word problems using addition or subtraction

Example: "Ravi had 356 marbles. He gave 129 to his friend. How many are left?"

Solve your own problems and ask a friend to try them!

Learning Outcome: Develop problem-creation and solving skills

Bonus: Math Art

Activity 5: Number Mandala (Math + Art)

Draw a circular pattern where numbers are repeated in a beautiful design (e.g., 2, 4, 6, 8...)

Use colors to decorate and make it artistic

Learning Outcome: Integrate math with creativity

Instructions for Students:

Complete your work in a scrapbook or notebook

Use colors, drawings, and creativity

Write neatly with proper heading for each activity

Submit your work after the summer vacation ends

English

English Reader :-

Chapter 1. My juggling granny

Chapter 2. Gopal the jester .

Learn both chapters from the Notebook.

And Read both chapter from the book.

English Grammar :-

Students have to fill the Grammar Book exercise .

Topic: Noun, pronoun, conjunction

Creative Assignment:-

Part 1: Newspaper Reading

Read a English newspaper daily and write down 5 main news headlines.

EVS

Reading section:-

Chapter 1. Teeth

Chapter 2. Human organ system

Learn both chapters from the Notebook.

And Read both chapter from the book.

Written work :-

Students have to fill the book exercise of chapter Teeth and Human organ system.

Creative work :-Dental Diagram:- draw a detail diagram of teeth labeling different parts.

Worksheet:-

Chapter:1(Addition And Subtraction)

Add the following:

1. 345 + 276 = _____
2. 589 + 412 = _____
3. 1324 + 2345 = _____
4. 678 + 987 + 345 = _____
5. 2056 + 1904 = _____

Subtract the following:

1. 764 - 329 = _____
2. 984 - 457 = _____
3. 2536 - 1421 = _____
4. 1000 - 678 = _____
5. 4095 - 2386 = _____

Solve the following:

1. 356 + 428-322 = _____
2. 972 – 586+555 = _____
3. 1345 + 2567-1045 = _____
4. 2030 – 1458+2656 = _____
5. 765 + 489 - 322 = _____

Add the following:

1.
  345
+ 267
_____

2.
  589
+ 412
_____

3.
  1324
+ 2345
_____

4.
  786
+ 543
_____

5.
  954
+ 789
_____

6.
  2056
+ 1904
_____

7.

THE ROYAL SAINIK VIDYAPEETH, HISAR
TRSVP
"ऊर्ध्वो भव"
तमसो मा ज्योतिर्गमय

1123
+ 876
_____

8.
698
+ 305
_____

9.
1495
+ 1205
_____

10.
888
+ 777
_____

Solve the following word problems:

1. Ali has 245 marbles. His friend gave him 178 more marbles. How many marbles does Ali have in total?

2. Library has 1,325 story books and 2,418 comic books. How many books are there in total?
3. Sara bought 589 apples and her brother bought 764 apples. How many apples did they buy altogether?
4. School has 1,265 boys and 1,348 girls. How many students are there in the school?
5. Train traveled 1,230 km on the first day and 1,089 km on the second day. What is the total distance covered in two days?
6. There are 1,235 girls and 1,389 boys in a school.How many students are there in total?
7. Meena had ₹1,500. She spent ₹775 on a school bag.How much money is left with Meena?
8. A car traveled 965 km in one trip and 1,245 km in another.What is the total distance covered by the car?
9. A library had 3,000 books. 1,275 books were damaged due to water leakage.How many books are still in good condition?
10. A toy shop had 1,000 toys. 389 were sold in the morning and 476 in the evening.How many toys are left in the shop?

Chapter:2 (Numbers)
Section A: **Number Names and Numerals**
1. Write the number name of 3,456
2. Write the numeral for: Two thousand eight hundred ninety
3. Write the number name of 9,103
4. Write the numeral for: Six thousand seven hundred fifteen
5. Write the smallest 4-digit number
6. Write the greatest 4-digit number
7. Write 3 numbers between 4,200 and 4,300
8. Write the expanded form of 7,538

9. Write the standard form of: 3000 + 400 + 60 + 8
10. Write the place value of 6 in 6,491

Section B: Comparing and Ordering Numbers

1. Circle the greatest: 3856, 3685, 3865
2. Circle the smallest: 7924, 7492, 7294
3. Arrange in ascending order: 3201, 3012, 3120, 3102
4. Arrange in descending order: 2506, 2650, 2560
5. Use >, < or = : 4592 ___ 4952
6. Use >, < or = : 7621 ___ 7261
7. Which number is greater: 8400 or 8040?
8. Which number is smaller: 2901 or 2190?
9. Write the next 3 numbers after 3,998
10. Write the 3 numbers before 2,005

Section C: Place Value and Face Value

11. What is the place value of 5 in 5,472?
12. What is the face value of 5 in 5,472?
13. Write the number in expanded form: 9,108
14. Write the number: 4000 + 200 + 0 + 9
15. In 8,325 what is at hundreds place?
16. In 3,617 what is at thousands place?
17. What is the sum of the place values of 3 and 1 in 3,401?
18. Write the numeral formed by: 4 thousands, 3 hundreds, 0 tens, 2 ones
19. Write the place value of 7 in 7,007
20. Write the face value of 9 in 1,928

Section D: Roman Number, Rounding Off

1. Write the Roman numeral for the following numbers:

a) 5 = _____
b) 10 = _____
c) 15 = _____
d) 20 = _____
e) 29 = _____

2. Match the following:

Hindu-Arabic	Roman Numeral
9	A. XV
14	B. IX
25	C. XXV
15	D. XIV
19	E. XIX

3. Write the Hindu-Arabic numeral for the following Roman numerals:
a) XII = _____
b) XVII = _____
c) XXIX = _____
d) IV = _____
e) XXX = _____
4. Fill in the blanks with the correct Roman numeral:
a) 7 = _____
b) 11 = _____
c) 18 = _____
d) 23 = _____
e) 30 = _____
5. Tick the correct Roman numeral:
   a) What is the Roman numeral for 16?

   [a] XIV [b] XVI [c] XIX
   b) What is the Roman numeral for 21?

   [a] XXI [b] XII [c] XXX
6. Round 2,145 to nearest 10
7. Round 3,294 to nearest 100
8. Round 5,698 to nearest 1,000
9. Round 567 to nearest 100
10. Round 7,499 to nearest 100

Section E: Application and Puzzles

1. What number should be added to 3,400 to get 5,000?
2. I am a 4-digit number. My thousands digit is 4, hundreds is 2, tens is 0, and ones is 9. Who am I?
3. Write the successor of 6,789
4. Write the predecessor of 3,000
5. Write the Roman numeral of 25
6. Fill in the blank: 5,000 = ___ thousands
7. Write the number name of 2, 54, 335
8. The sum of two numbers is 6,000. One number is 3,250. Find the other.
9. Write the number name of 10,000
10. Write the number name of 2, 34, 675

Name: _____

The Painted Desert

The Painted Desert, located in Arizona, covers 93,500 acres and stretches over 160 miles. It is called "painted" because of it has colored rocks that look like they were painted. This colorful desert has cliffs and hills. It also has trees that turned to stone long ago. These trees are located in a place called, "the Petrified Forest."

. . . . . .

Directions: Answer each question with a complete sentence.

1. Where is the Painted Desert located?

_____

2. Why is it called "painted"?

_____

_____

3. How many acres of land does it cover?

_____

4. How many miles long is the Painted Desert?

_____

5. Name two things you might see in the Painted Desert.

_____

6. What happened to some of the trees here?

_____

_____

Name _____

HOMOPHONES

HOMOPHONES are words that sound the same but have different meanings and spellings.

Color the homophone that completes each sentence, then write it in the blank.

1. I got a dress _____ my birthday.

   for four

2. I _____ the dog barking.

   here hear

3. A rabbit can dig a _____ in the ground.

   hole whole

4. My team _____ the soccer game.

   one won

5. Can you _____ your name?

   right write

6. A bird has _____ legs.

   too two

Name_____

CCSS 1.L.1.b Use common, proper, and possessive nouns.

Nouns

A *noun* names a person, place, or thing.

Directions: Look for the underlined noun in each sentence. Tell if the noun is a person, place, or thing.

1. The <u>store</u> is open on Sunday. **place**
2. The <u>car</u> was in front of the house. _____
3. She was going to catch the <u>ball.</u> _____
4. I could not see the <u>boy</u>. _____
5. Chips are my favorite <u>snack</u>. _____
6. I got two books from the <u>library</u>. _____
7. My <u>teacher</u> is very nice to the class. _____
8. We saw the last <u>leaf</u> fall. _____
9. He left his bag at the <u>school</u>. _____
10. The <u>doctor</u> gave me a sucker. _____

© Downloaded freely from www.theteachersguide.com

Name: ..... Date:.....

SINGULAR-PLURAL NOUNS

Write the plurals of these nouns.

toy _____

lion _____

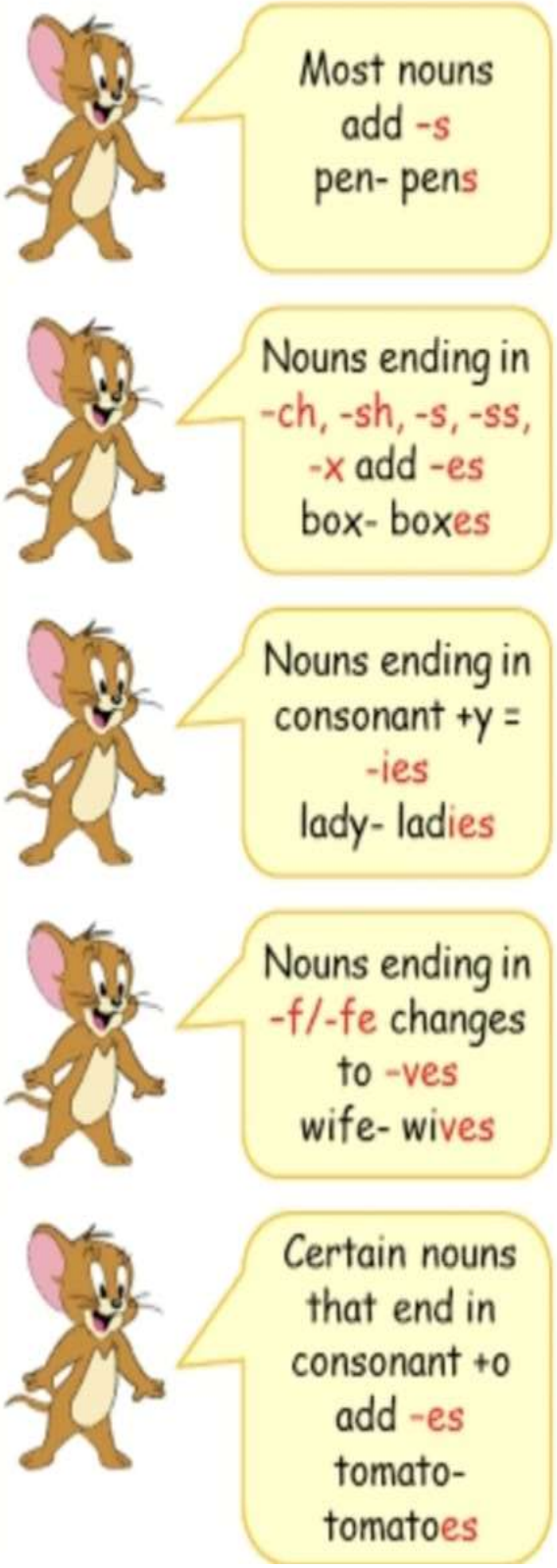

country _____

witch _____

scarf _____

gentleman _____

baby _____

door _____

mouse _____

ox _____

leaf _____

brush _____

gas _____

pony _____

city _____

lady _____

संज्ञा

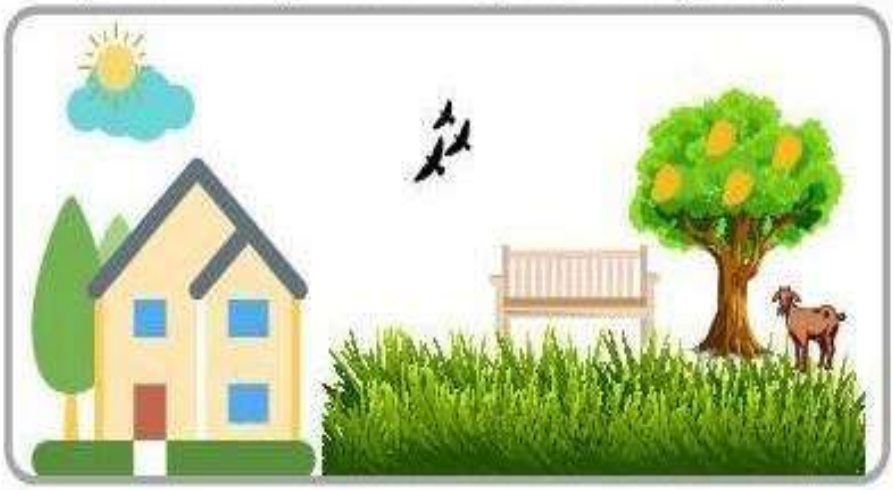

चित्र को ध्यान से देखकर खाली स्थान भरो।

(बकरी बादल आम पक्षी बेंच खिड़कियाँ)

- आकाश में तीन..... उड़ रहे हैं।
- चित्र में .....का एक पेड़ है।
- पेड़ के पास एक..... रखी है।
- सूरज..... के पीछे छिप गया है।
- घर में तीन नीले रंग की.....है।
- चित्र में.....घास खा रही है।

विलोम शब्द

निम्नलिखित शब्दों के विलोम शब्द लिखिए

आज -_____ अल्प -_____

लाल -_____ उच्च -_____

दिन -_____ दया -_____

ऊपर -_____ पुण्य -_____

रोना -_____ अनपढ़ -_____

स्त्री -_____ मीठा -_____

लड़का -_____ नरम -_____

बेटा -_____ पाचक -_____

सच -_____ शिक्षित -_____

काला -_____ अमीर -_____

कच्चा -_____ सुखी -_____

अंदर -_____ अंत -_____

आग -_____ अनेक -_____

देना -_____ अनुराग -_____

जागना -_____ उजाला -_____

समानार्थी शब्द

निम्नलिखित शब्दों के समानार्थी शब्द लिखिए।

पेड़ - ----------	दोस्त - ----------
रात - ----------	सूरज - ----------
दिन - ----------	सांप - ----------
चंद्रमा - ----------	हाथी - ----------
सूरज - ----------	आवाज - ----------
आकाश - ----------	भोजन - ----------
पिता - ----------	सहेली - ----------
माँ - ----------	दिल - ----------
पुत्री - ----------	मस्तिष्क - ----------
पुत्र - ----------	महिला - ----------
सोना - ----------	बेटा - ----------
पानी - ----------	राजा - ----------
पक्षी - ----------	भिखारी - ----------
भाई - ----------	नदी - ----------
किताब - ----------	बादल - ----------

पानी का जादू

पप्पु एक छोटे से गाँव में रहता था। गरमी के दिनों में उसके गाँव में पानी की कमी हो जाती थी। एक दिन, पप्पु ने खुदाई करते समय एक बड़े पत्थर को हिलाया। तभी उसके पास से पानी की एक छोटी धारा बहने लगी। पप्पु ने खुशी-खुशी पानी पीना शुरू किया। अचानक, पानी की धारा बड़ी हो गई और वह एक छोटे से नदी बन गई। सभी गाँववाले आकर पानी पीने लगे और उनकी मुश्किलें खत्म हो गई।

प्रश्न:

1. पप्पु के गाँव में किसकी कमी होती थी?

_____

2. पप्पु ने कैसे गाँववालों की मदद की?

_____

3. पानी की धारा कैसे बड़ी हुई?

_____

4. इस कहानी से हमें क्या सीख मिलती है?

_____

www.creativeworksheetshub.com

लिंग बदलिए

छात्र -

धोबी -

हाथी -

क्षत्रिय -

शिक्षक -

वृद्ध -

कवि -

गायक -

मुर्गा -

चूहा -

वृद्धा | चूहिया | मुर्गी | गायिका

हथिनी | कवयित्री | क्षत्राणी | धोबिन

शिक्षिका | छात्रा

Name _____ Date _____

Teeth Worksheet

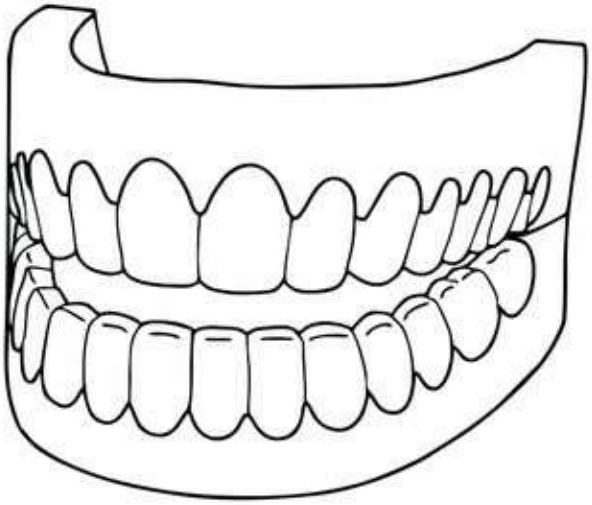

Colour these teeth according to the key below!

Incisors - green
Canine - purple
Premolar - blue
Molar - pink
Wisdom - orange

Answer these questions!

1. What is the main function of your teeth?

.....

2. What are the functions of incisors?

.....

3. What is the function of canines?

.....

4. What are the functions of premolar and molars?

.....

5. What are the functions of wisdoms?

.....

Digestive System

1.

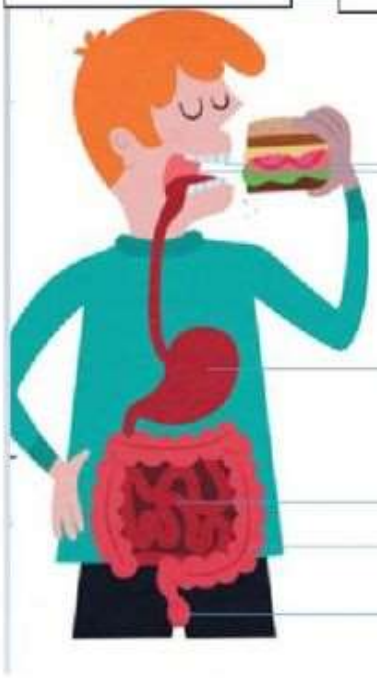

Drag and drop the main parts or organs in the drawing:

Small intestine	Mouth	Stomach
Teeth	Anus	Large intestine

2. Read the text and select the right option:

We chew food with our _____.

The _____ breaks the food into nutrients.

The _____ absorbs the nutrients.

The _____ takes waste to the _____.

The waste goes out through the _____.

Name: _____ Date: _____

IDENTIFYING BODY ORGANS

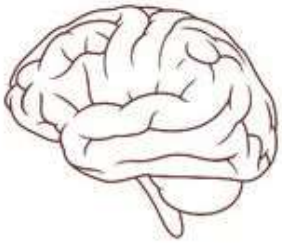

_____

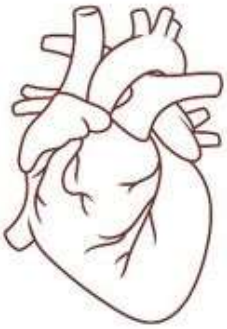

_____

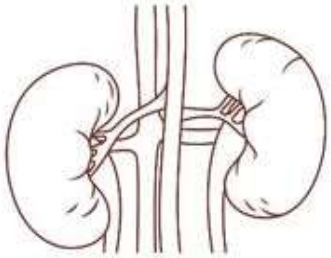

_____

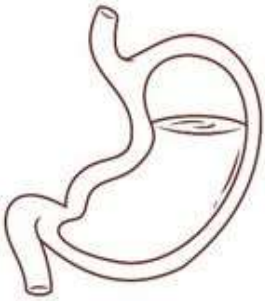

_____

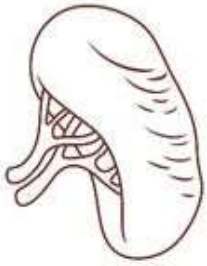

_____

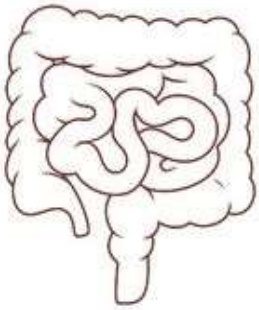

_____

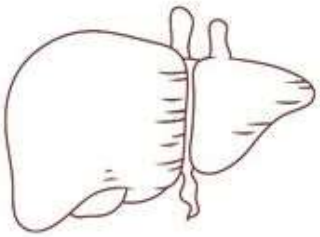

_____

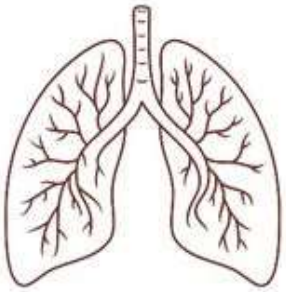

_____

STUDY444.COM

Name _____ Date _____

Our Internal Organs- Functions

Name the organ and write its function.

brain	heart	lungs	stomach

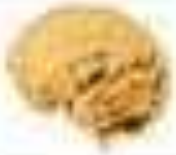

Breathes in oxygen & breathes out carbon-di-oxide

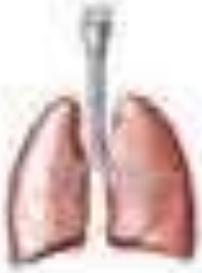

Digests the food we eat.

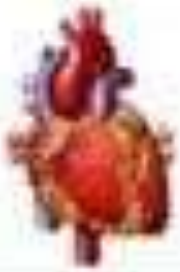

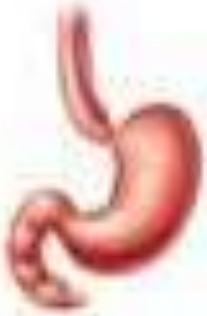

Controls all our organs & other body parts through messages. Also is a storage for our memory.

Pumps blood to our whole body.